Mock exam review - geometry and trigonometry *[48 marks]*

1.

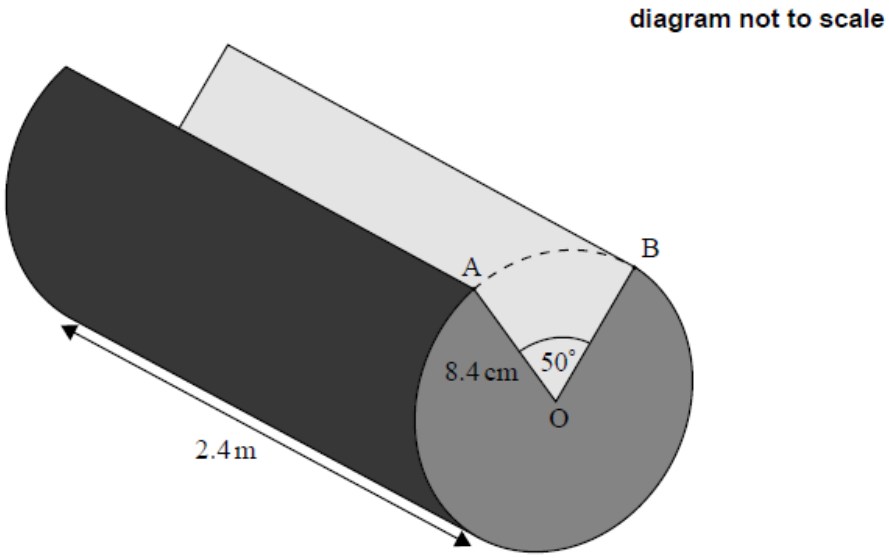

Helen is building a cabin using cylindrical logs of length 2.4 m and radius 8.4 cm. A wedge is cut from one log and the cross-section of this log is illustrated in the following diagram. *[4 marks]*

Find the volume of this log.

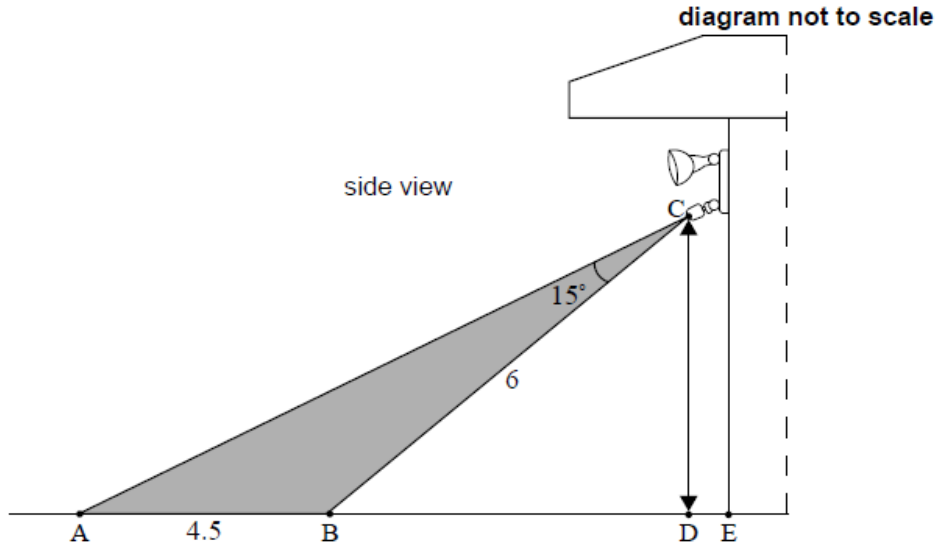

Ollie has installed security lights on the side of his house that are activated by a sensor. The sensor is located at point C directly above point D. The area covered by the sensor is shown by the shaded region enclosed by triangle ABC. The distance from A to B is 4.5 m and the distance from B to C is 6 m. Angle AĈB is 15°.

2a. Find CÂB. *[3 marks]*

2b. Point B on the ground is 5 m from point E at the entrance to Ollie's house. He is 1.8 m tall and is standing at point D, below the sensor. He walks towards point B. *[5 marks]*

Find the distance Ollie is **from the entrance to his house** when he first activates the sensor.

A farmer owns a triangular field ABC. The length of side $[\mathrm{AB}]$ is $85\ \mathrm{m}$ and side $[\mathrm{AC}]$ is $110\ \mathrm{m}$. The angle between these two sides is 55°.

3a. Find the area of the field. *[3 marks]*

3b. The farmer would like to divide the field into two equal parts by constructing a straight fence from A to a point D on $[\mathrm{BC}]$. *[6 marks]*

Find BD. Fully justify any assumptions you make.

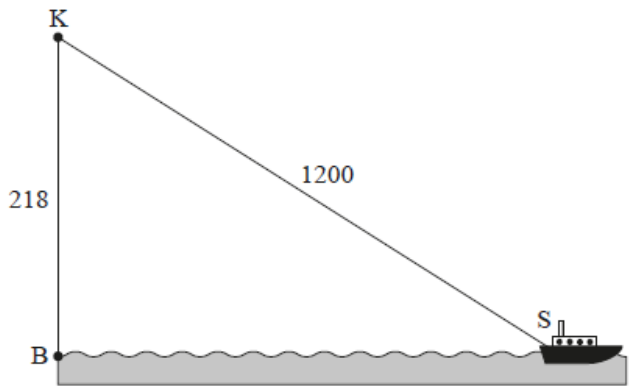

diagram not to scale

Kacheena stands at point K, the top of a $218\ \mathrm{m}$ vertical cliff. The base of the cliff is located at point B. A ship is located at point S, $1200\ \mathrm{m}$ from Kacheena.

This information is shown in the following diagram.

4a. Find the angle of elevation from the ship to Kacheena. *[2 marks]*

4b. Find the horizontal distance from the base of the cliff to the ship. *[2 marks]*

4c. Write down your answer to part (b) in the form $a \times 10^k$ where $1 \leq a < 10$ and $k \in \mathbb{Z}$. *[2 marks]*

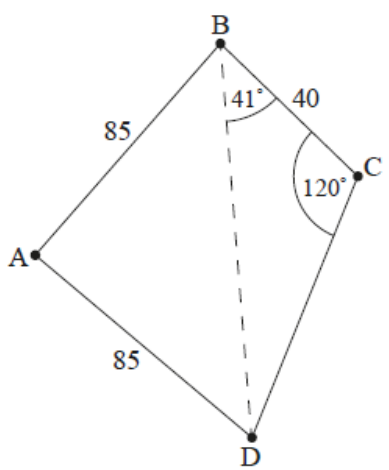

diagram not to scale

The following diagram shows a park bounded by a fence in the shape of a quadrilateral ABCD. A straight path crosses through the park from B to D.

$\mathrm{AB} = 85\ \mathrm{m},\ \mathrm{AD} = 85\ \mathrm{m},\ \mathrm{BC} = 40\ \mathrm{m},\ \mathrm{C\widehat{B}D} = 41^\circ,\ \mathrm{B\widehat{C}D} = 120^\circ$

5a. Write down the value of angle BDC. *[1 mark]*

5b. Hence use triangle BDC to find the length of path BD. *[3 marks]*

5c. Calculate the size of angle $\mathrm{B\widehat{A}D}$, correct to five significant figures. *[3 marks]*

The size of angle $\mathrm{B\widehat{A}D}$ rounds to 77°, correct to the nearest degree. Use $\mathrm{B\widehat{A}D} = 77^\circ$ for the rest of this question.

5d. Find the area bounded by the path BD, and fences AB and AD. *[3 marks]*

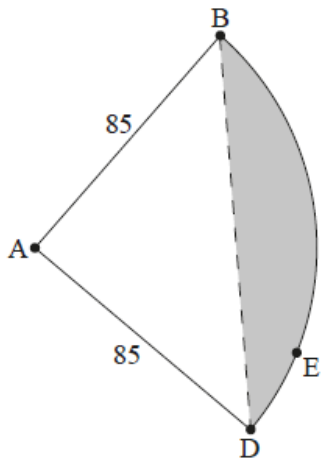

diagram not to scale

A landscaping firm proposes a new design for the park. Fences BC and CD are to be replaced by a fence in the shape of a circular arc BED with center A. This is illustrated in the following diagram.

5e. Write down the distance from A to E. *[1 mark]*

5f. Find the perimeter of the proposed park, ABED. *[3 marks]*

5g. Find the area of the shaded region in the proposed park. *[3 marks]*

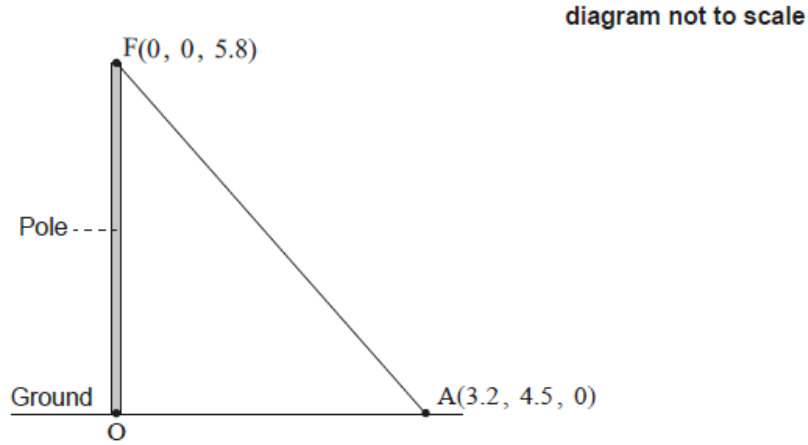

A vertical pole stands on horizontal ground. The bottom of the pole is taken as the origin, O, of a coordinate system in which the top, F, of the pole has coordinates $(0,\ 0,\ 5.8)$. All units are in metres.

The pole is held in place by ropes attached at F.

One of the ropes is attached to the ground at a point A with coordinates $(3.2,\ 4.5,\ 0)$. The rope forms a straight line from A to F.

6a. Find the length of the rope connecting A to F. *[2 marks]*

6b. Find $\mathrm{F\hat{A}O}$, the angle the rope makes with the ground. *[2 marks]*

© International Baccalaureate Organization 2023
International Baccalaureate® - Baccalauréat International® - Bachillerato Internacional®
International Baccalaureate® Baccalauréat International Bachillerato Internacional
Printed for 2 SPOLECZNE LICEUM